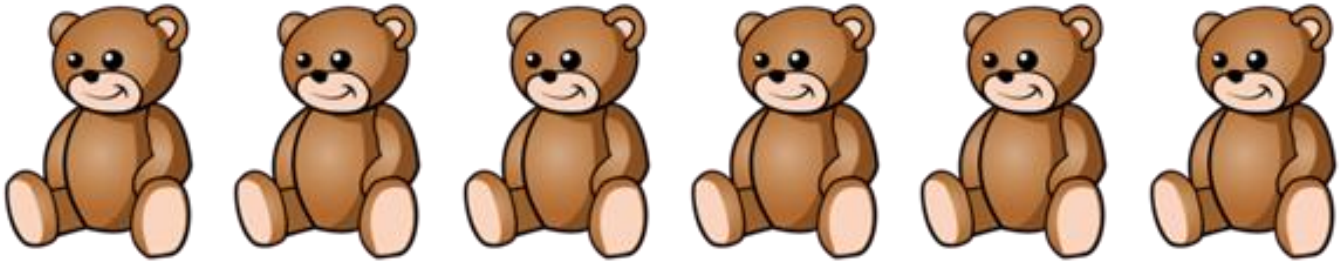

How many teddy bears are there?

There are __ teddy bears.

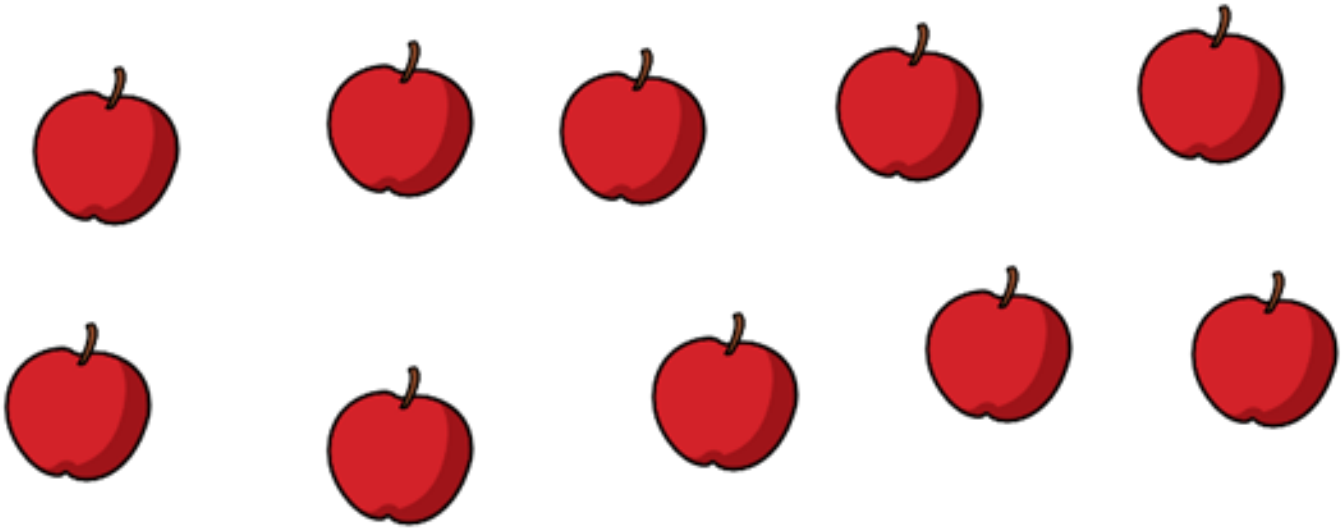

Circle 7 apples.

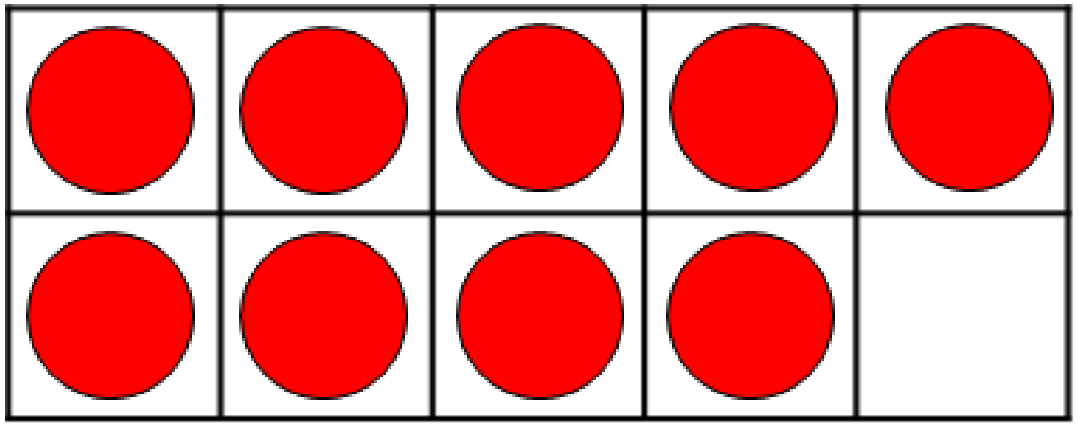

How many counters are there?

There are ___ counters.

Circle the number four.

1 3 4 6

Circle the smallest number.

7 2 10 9

Complete the missing numbers.

6	5	4				

Complete the boxes.

1 more than 7 is ☐

1 more than ☐ is 5

Write a number in each box to complete the sentences.

7 is greater than $\square$

$\square < 3$

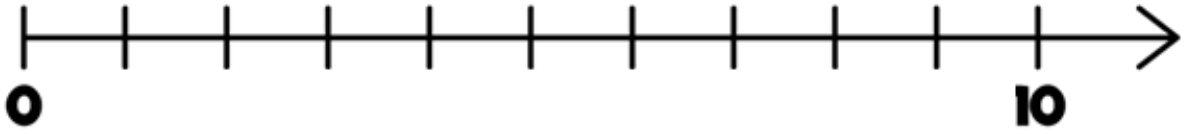

Draw an arrow to number 3

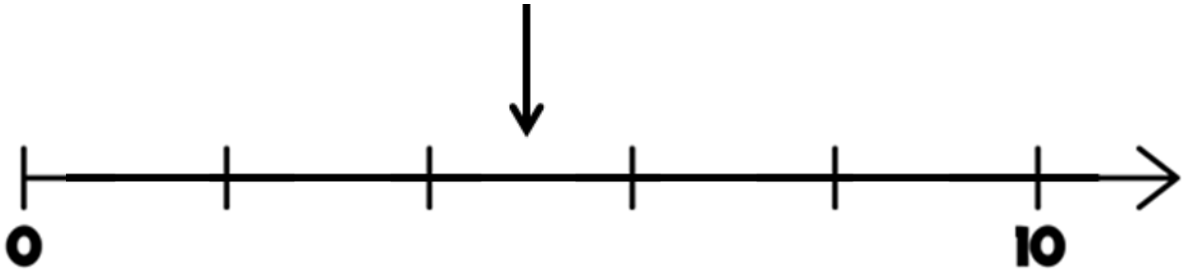

What number is the arrow pointing to?

The arrow is pointing to the number ___